5 Speckled Frogs

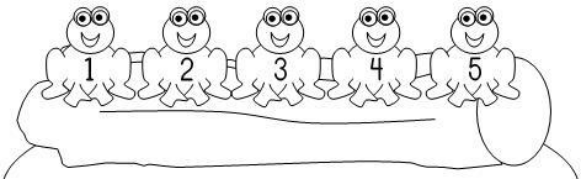	5 - ☐ = ☐
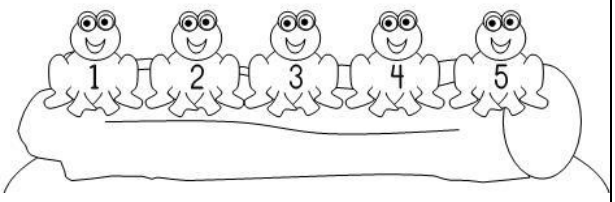	5 - ☐ = ☐
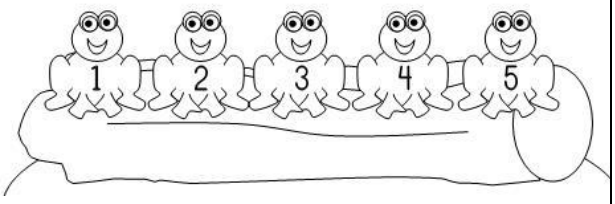	5 - ☐ = ☐
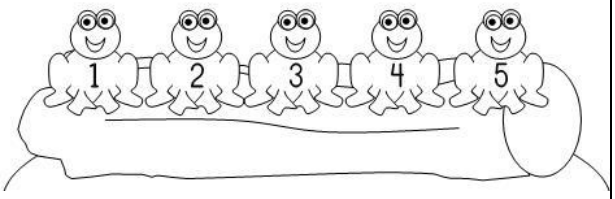	5 - ☐ = ☐
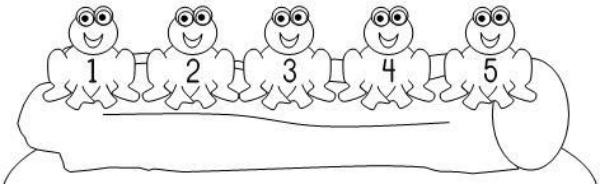	5 - ☐ = ☐