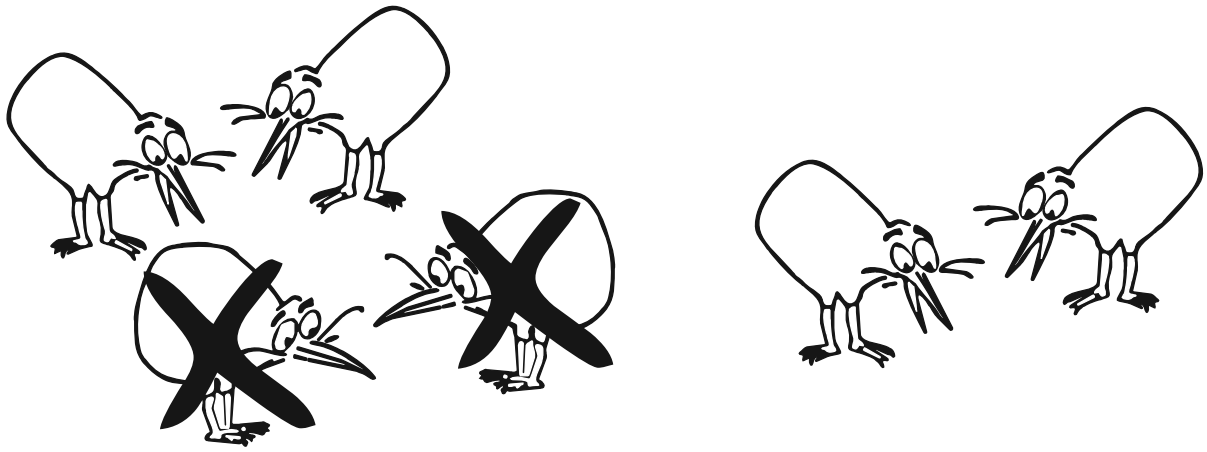

4 kiwis.
Take away 2 kiwis.
How many are left?

4 - 2 = ☐

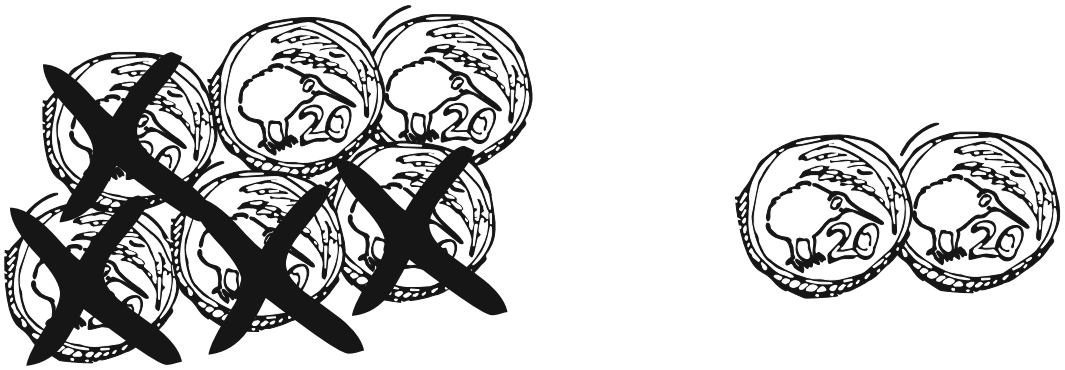

6 coins.
Take away 4 coins.
How many are left?

6 - 4 = ☐

Mighty Math © Mahobe Resources (NZ) Ltd

You fill in the missing spaces.

Cats

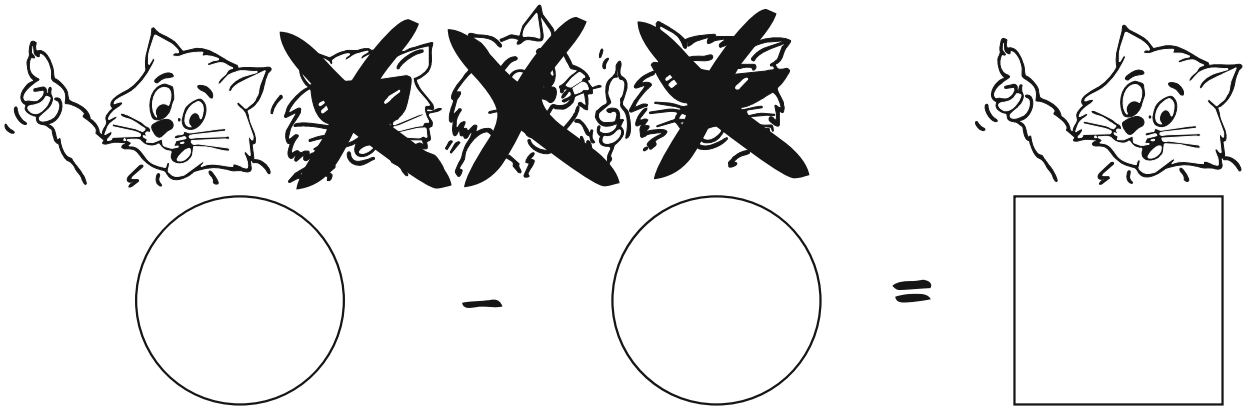

Bees

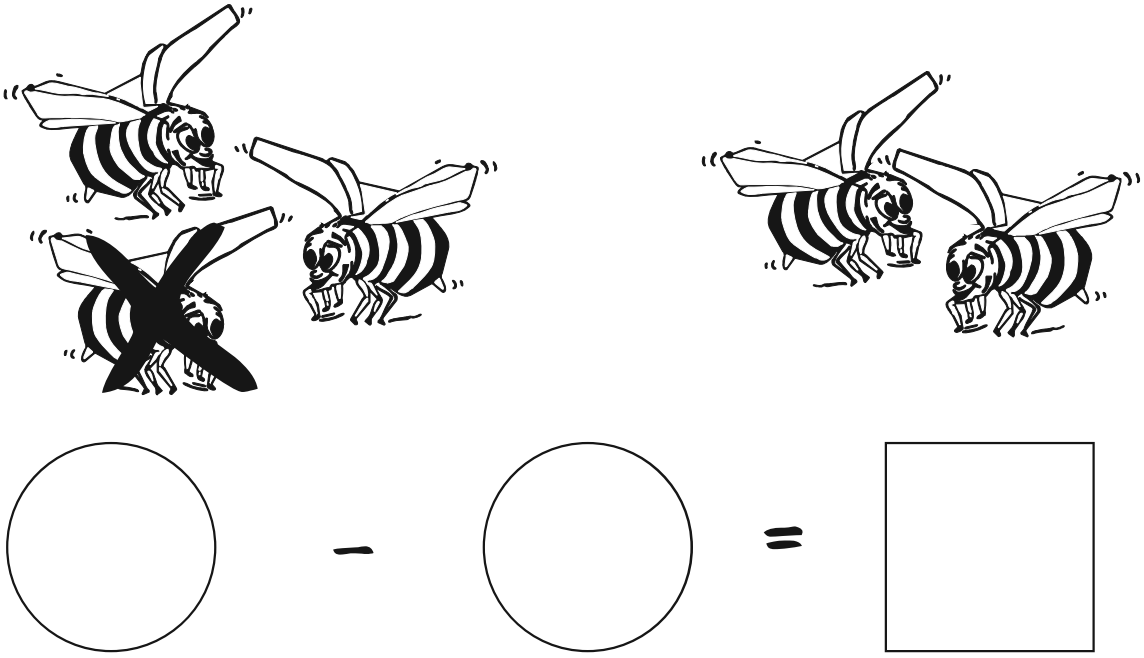

Apples

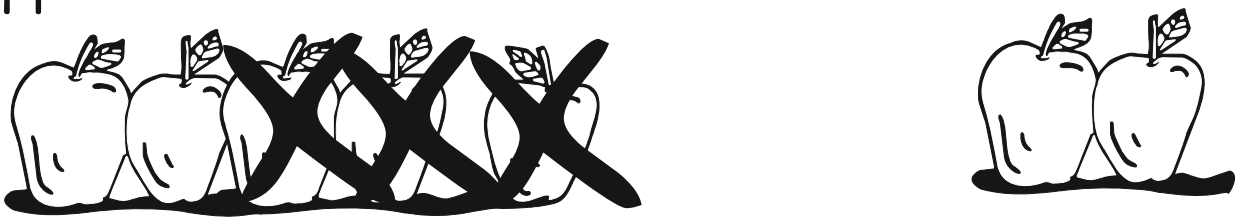

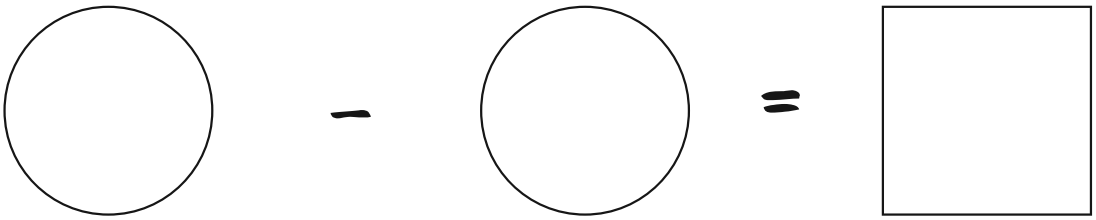

Flowers

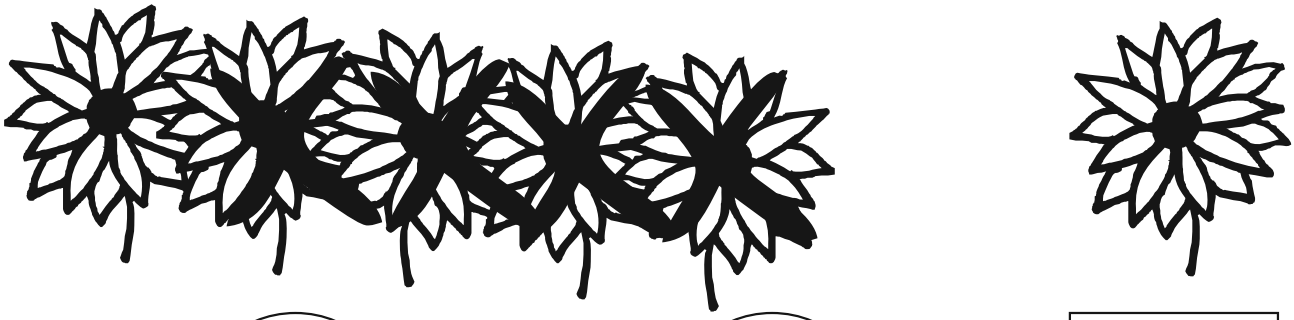

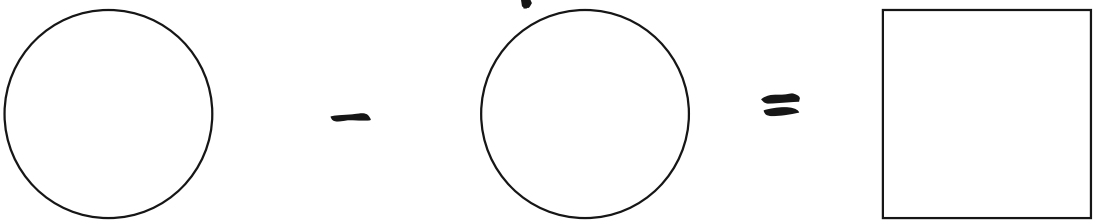

Spiders

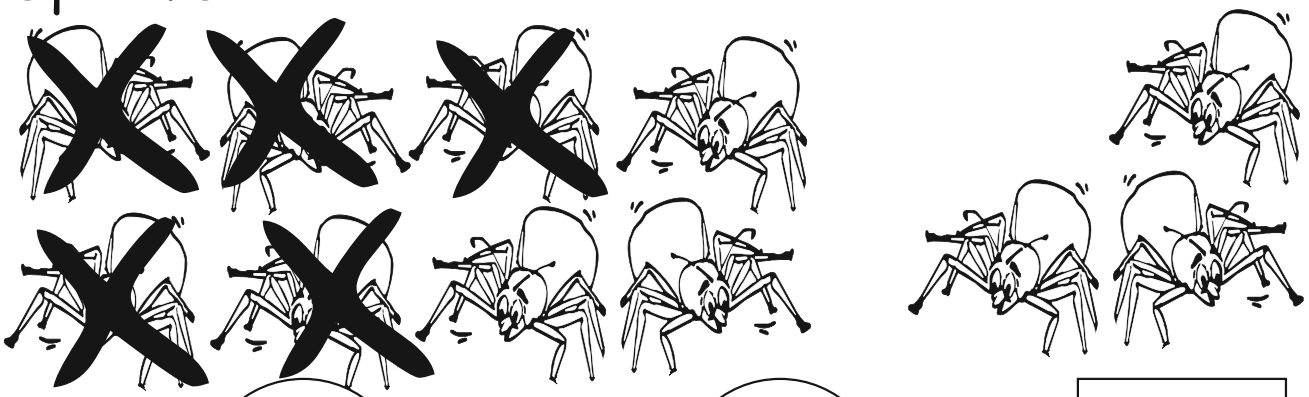

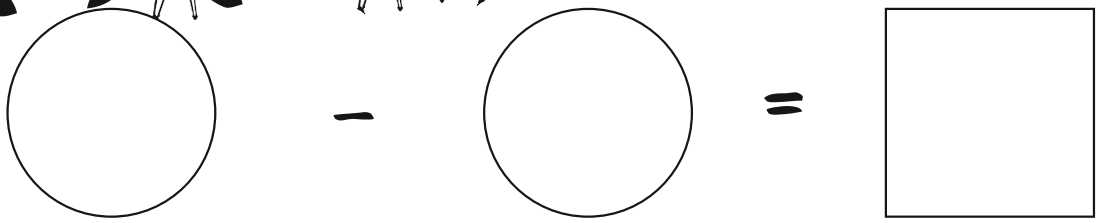

Mighty Math © Mahobe Resources (NZ) Ltd